**Problem 4: 2-3 Trees**

**After inserting all the nodes:**

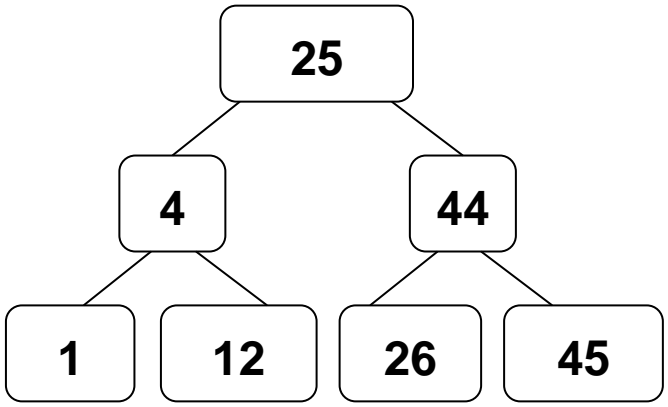


**After adding 5, 42**

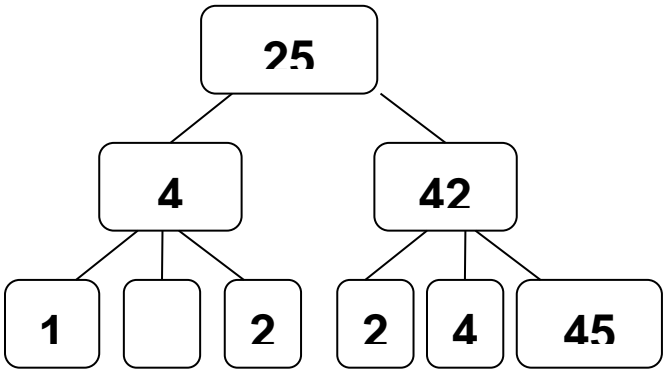


**Problem 5 (B Trees):**

**After inserting all the nodes:**

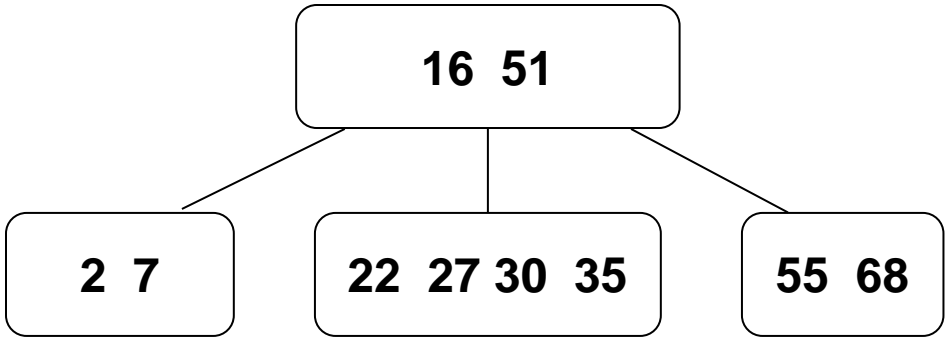


**After inserting 9, 36:**

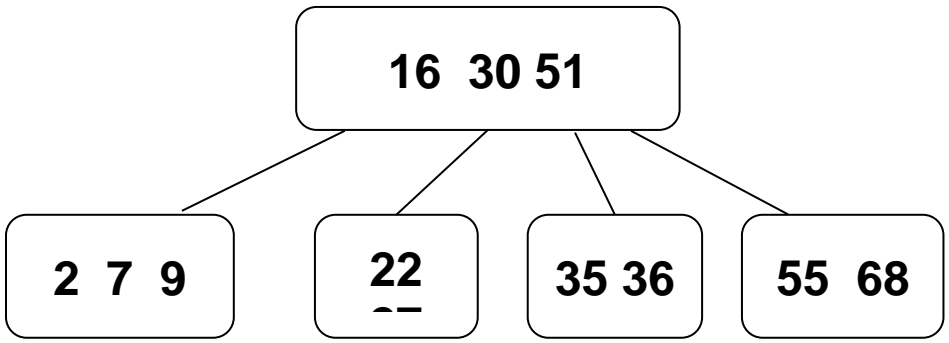